Week 17 - Year 1 Maths – Time - Lesson 4

Times of Day:

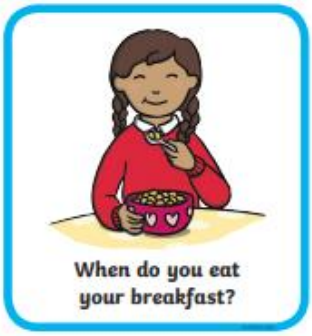

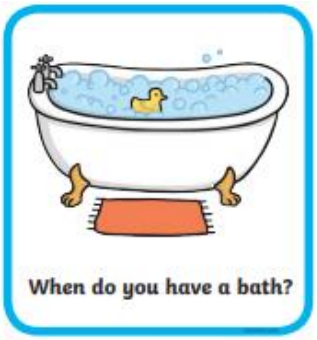

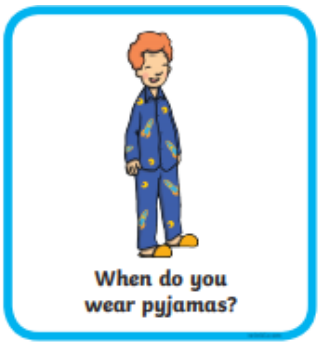

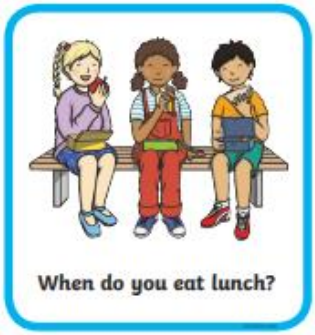

Can you work out what time of day you would do these activities in?

Write or draw them in the grid below:

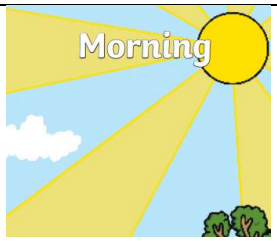	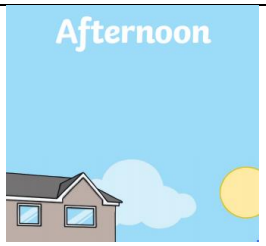	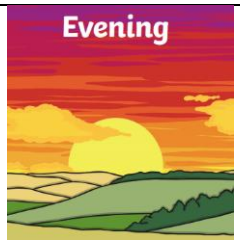	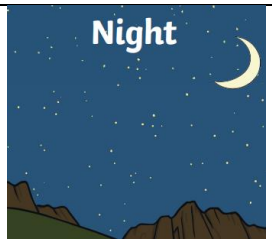

Can you add some more of your own?