Year 3/4 – Maths – Time

Week 17

Lesson 2

GP

Fill in the correct time.

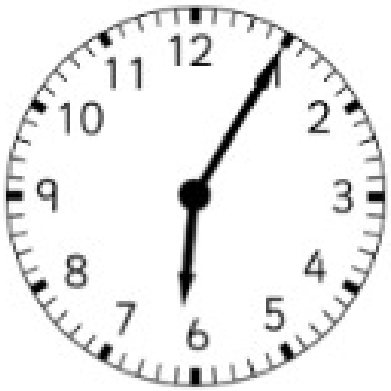

5 minutes past 6

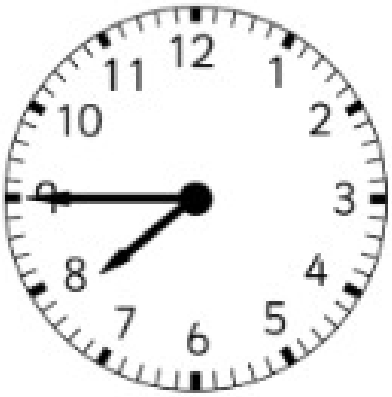

Quarter to 8

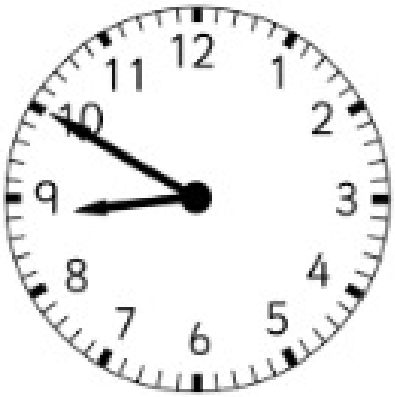

10 minutes to 9

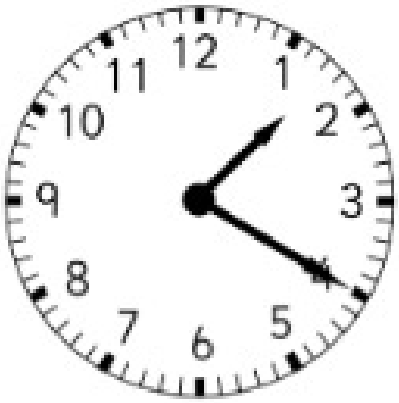

20 minutes past 1

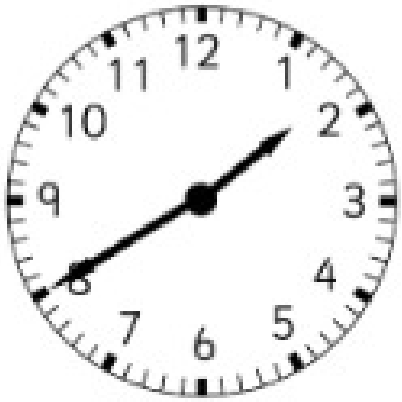

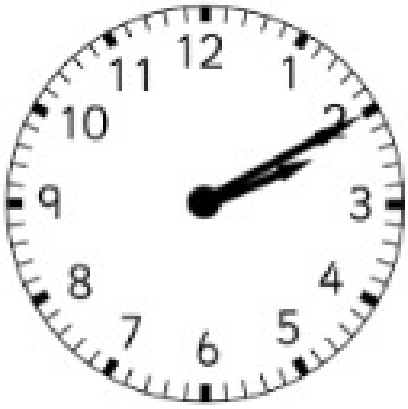

20 minutes to 2 10 minutes past 2

IP

Which clock shows 10 past 2?

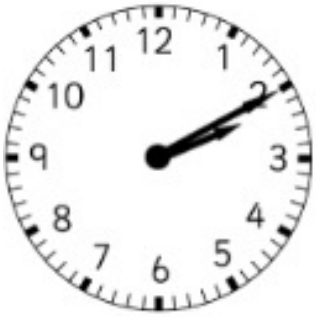

✓

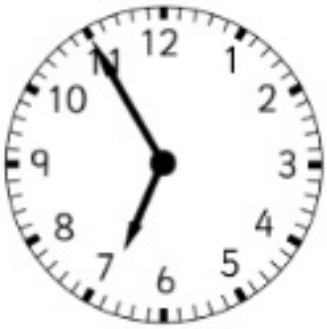

✕

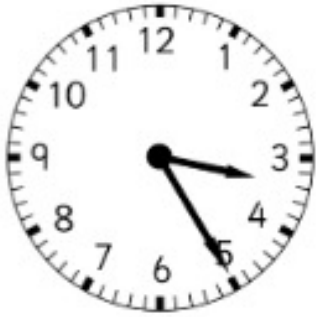

✕

Write the correct time underneath each clock.

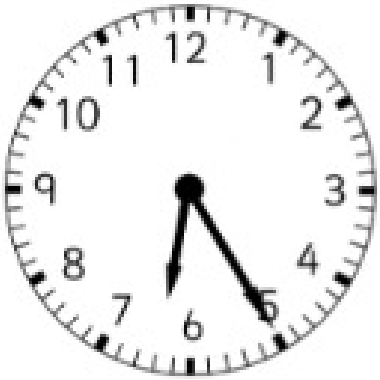

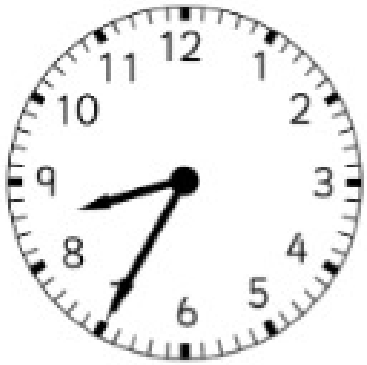

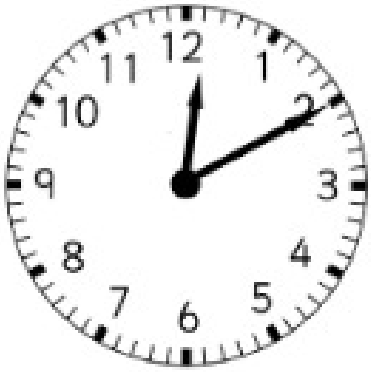

25 minutes past 6 25 minutes to 9 10 minutes past 12

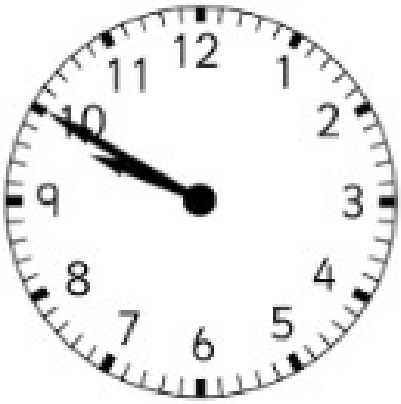

10 minutes to 10

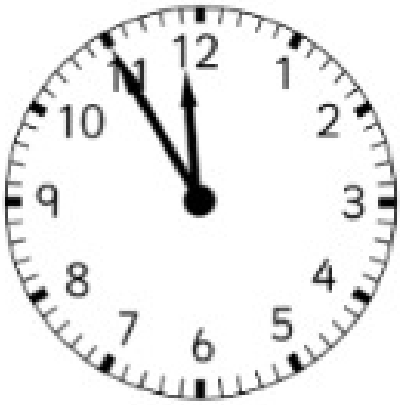

5 minutes to 12

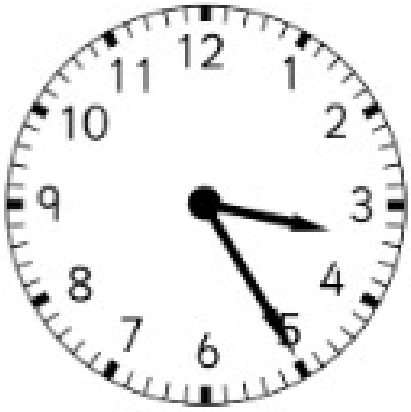

25 minutes past 3